Name:_____

Perimeter

Directions: Trace the outside lines of the rectangles. Count the outside of each outer unit square to find the area of the rectangle.

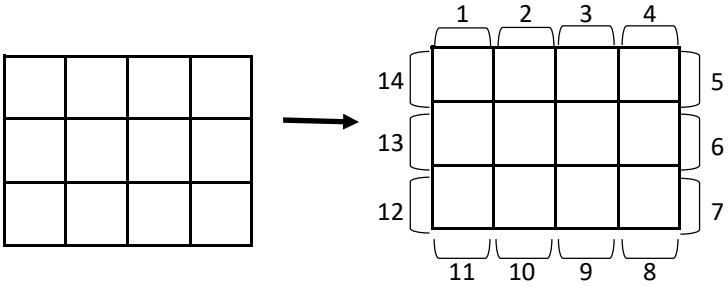

perimeter = 14 units

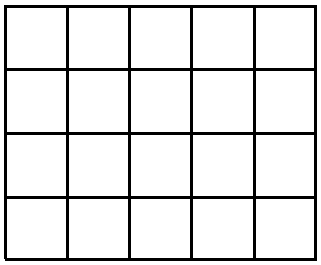

perimeter = _____ units

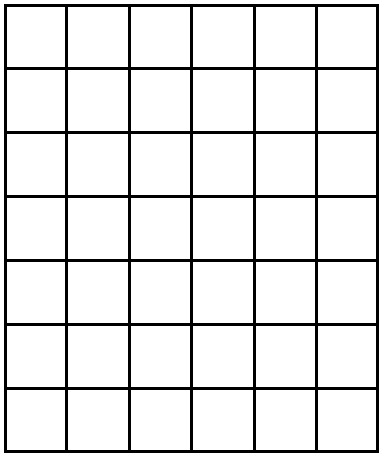

perimeter = _____ units

Clip art/fonts used with permission from DJ Inkers djinkers.com

© www.theteachersguide.com

Name:_____

Perimeter

Directions: Trace the outside lines of the rectangles. Count the outside of each outer unit square to find the area of the rectangle.

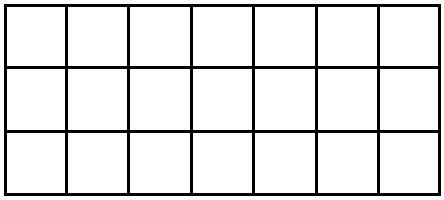

perimeter = _____ units

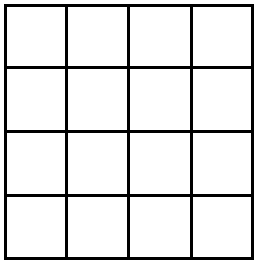

perimeter = _____ units

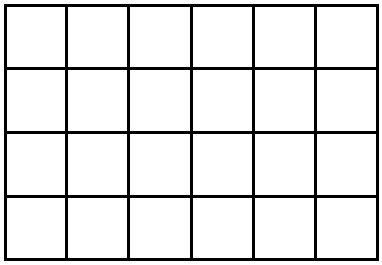

perimeter = _____ units

Clip art/fonts used with permission from DJ Inkers djinkers.com

© www.theteachersguide.com